Young Genius Foundation
BE THE NEXT GENIUS

Class 1 Sample Question:

English:

1. Choose the odd word out.
(A) Railway station (B) River (C) Train (D) Bogie

2.

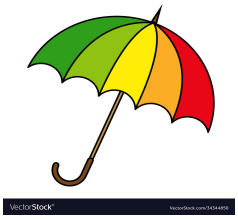

Identify the picture and fill in the blanks to form the correct spelling.

UMBRE_ _A

(A) UMBRE L L A

(B) UMBRE L A A

(C) UMBRE E L A

(D) None of these

3. Identify the verb.

Rohit is going to school.

(A) Rohit (B) going (C) School (D) To

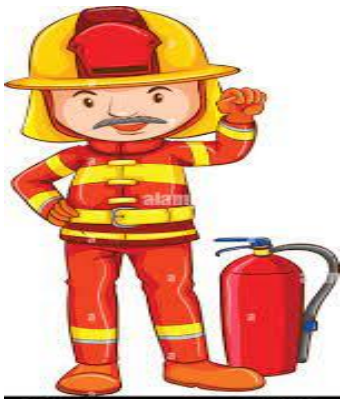

For que 4 & 5.From the given picture, answer the following questions

4.My Name is Aarav, i am a _____
(A) Plumber
(B) Doctor
(C) Firefighter
(D) Teacher

5.My job is to control _____ in the building .

(A) Electricity
(B) Fire
(C) Security
(D) Patients

Mathematics and Aptitude:

6.

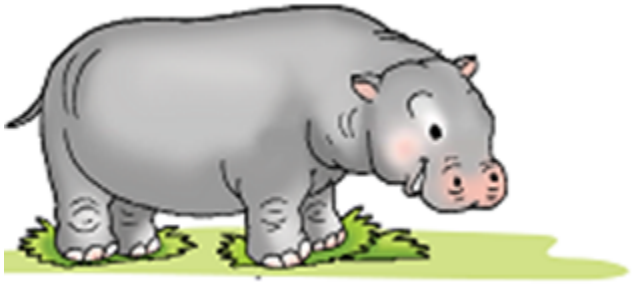

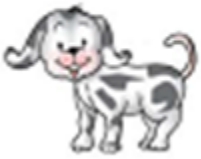

Select the **smaller** animal.

(A) 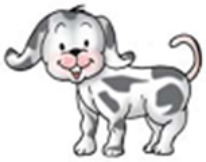

(B) 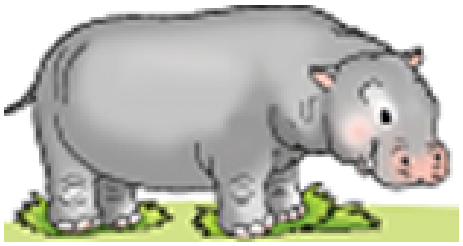

(C) Both are same

(D) None of these

7. Rinku has 20 balls. He gives 5 balls to his sister. How many balls does Rinku have now?

(A) 15 (B) 10 (C) 25 (D) 5

8.Select correct pair of similar shapes:

(A) 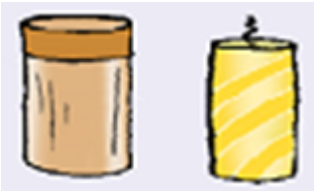

(B) 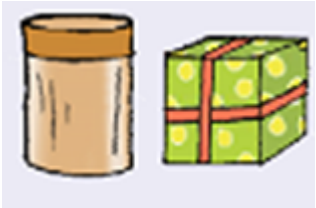

(C) 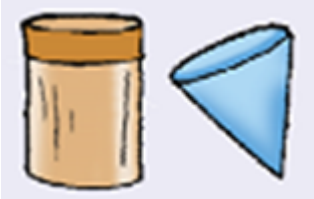

(D) 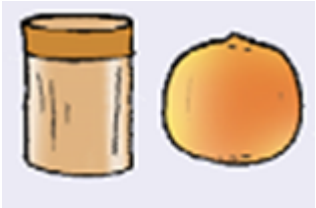

9.Which of the following shows a correct descending order?

(A)

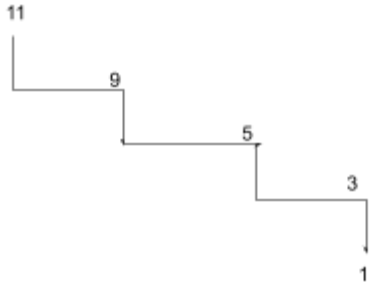

(B)

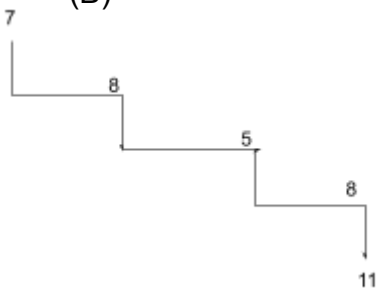

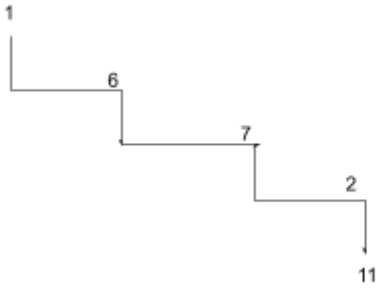

(C)

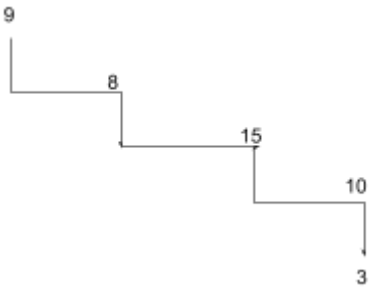

(D)

10.

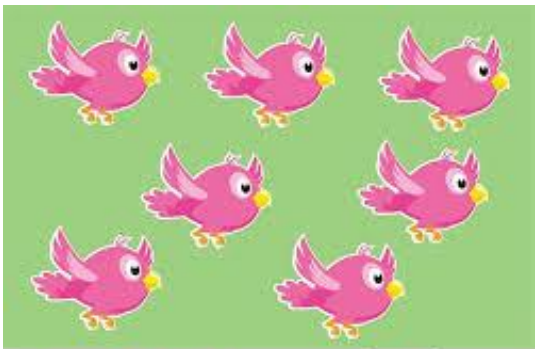

Count the number of birds

(A) Five (B) Six

(C) Three (D) Seven

Science:

11. What do humans take during breathing ?

(A) Water (B)Fire (C) Air (D) None of These

12.

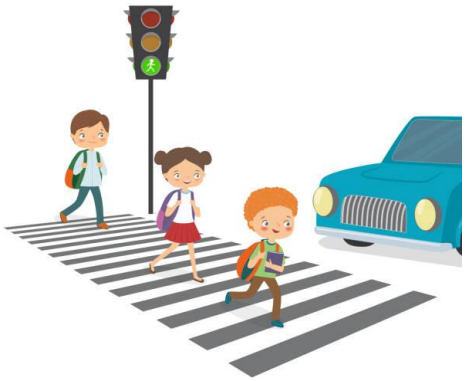

Look at the picture and complete the following sentence

Always cross the road at_____crossing.

(A)Tiger (B)Fox

(C)Zebra (D)Footpath

13.Which part of our body tells us the taste of food?

(A) Eye (B) Nose (C)Tongue (D)Hands

14.Choose the correct sequence of words to complete the paragraph given below.

Summer days are_____while winter days are_____. A strong wind blows on_____. Monsoon days are_____

(A) Cold, hot, a windy day, rainy (B) Rainy, cold, a hot day, windy

(C) Hot, cold, a windy day, rainy (D) Windy, hot, a rainy day, cold

General Knowledge

15. Which of the following is the National Fruit of India?

(A)Apple 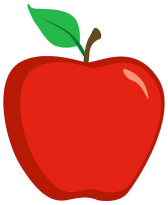

(B)Mango 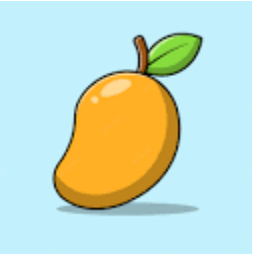

(C)Orange 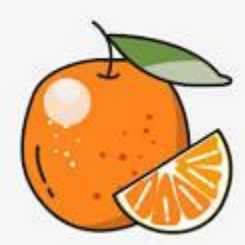

(D) Grapes 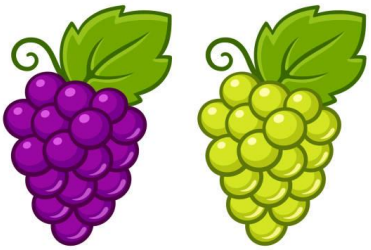

16. Who is the current Chief Minister of Delhi?

(A) Mr. Narendra Modi

(B) Mr. Ram Nath Kovind

(C) Mr. Arvind Kejriwal

(D) Mrs. Pratibha Patil

17.

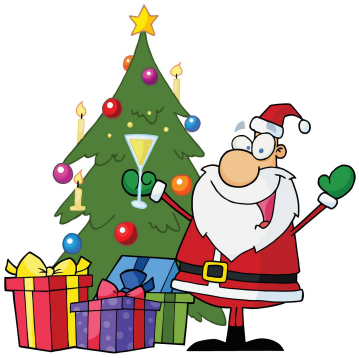

Identify the festival related to the picture shown

(A) Diwali

(B) Eid

(C) Holi

(D) Christmas

18.Tick the machine which we use inside the house

(A)Car

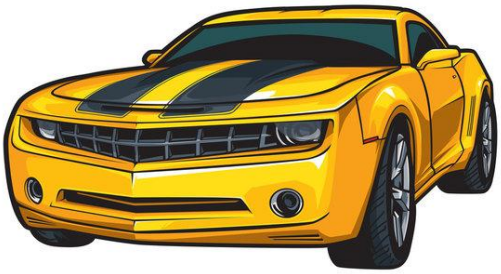

(B) Washing Machine

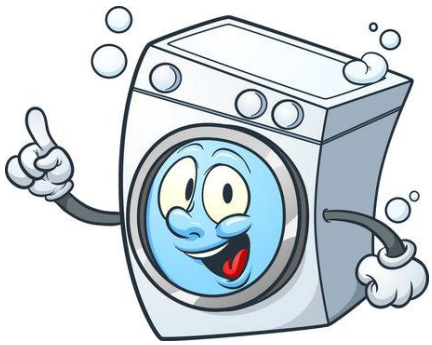

(C) Petrol Pump

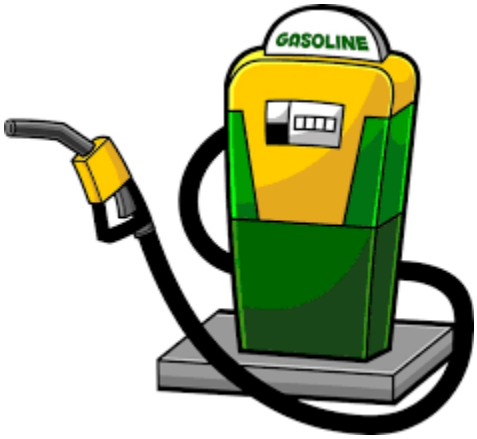

(D) Aeroplane

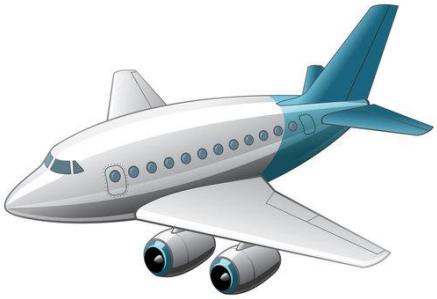

19. When someone helps me, I say_____ _.

(A) You are welcome

(B) Thank you

(C) Good morning

(D) Excuse me

Computer

20.A computer is a machine which helps us to _____.

(A) Play games (B) Watch movies (C) Listen to music (D) All of these

21.You hear sound from which part of a computer

(A)Mouse

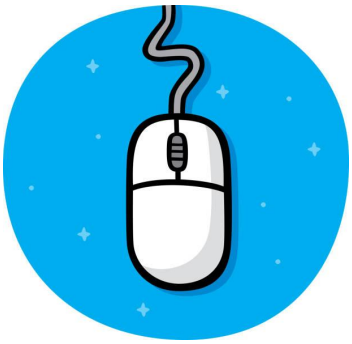

(B)Keyboard

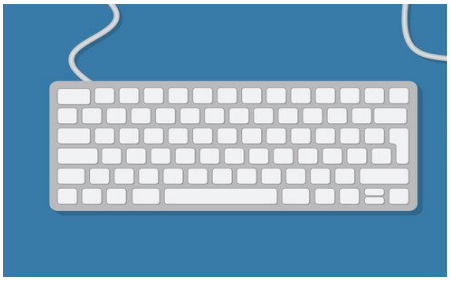

(C)Speaker

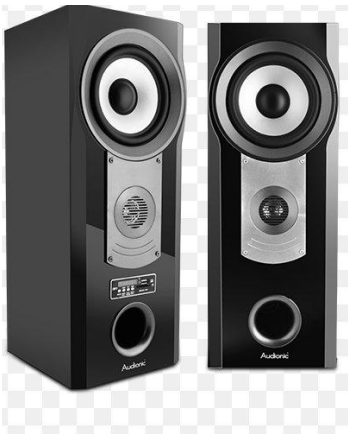

(D)Monitor

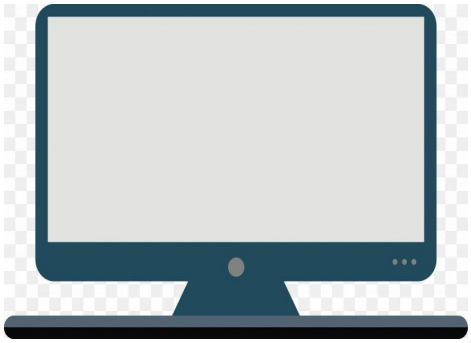

22.What does the CPU in a computer stand for?

(A) Control Processing Unit (B) Call Processing Unit

(C) Central Processing Unit (D) Copy Processing Unit

Answers:

1.B	2.A	3.B	4.C	5.B	6.A	7.A	8.A	9.A	10.D
11.C	12.C	13.C	14.C	15.B	16.C	17.D	18.B	19.B	20.D
21.C	22.C								